Summer Math Packet

First Grade Entering Second Grade

1. Complete the following packet over the summer to review First Grade Math skills.

2. Practice addition and subtraction Math facts to 20. It is important to review facts as often as possible.

   Here are a few suggestions on how to review Math facts:

   - ✓ Flashcards
   - ✓ You are encouraged to continue using www.xtramath.org to master Math facts.

3. Use the following website to further review the skills in this packet:

   - ✓ http://www.softschools.com/grades/1st_grade/math/

4. Use the 100 chart to identify 1 more, 1 less, 10 more and 10 less.

1	2	3	4	5	6	7	8	9	10
11	12	13	14	15	16	17	18	19	20
21	22	23	24	25	26	27	28	29	30
31	32	33	34	35	36	37	38	39	40
41	42	43	44	45	46	47	48	49	50
51	52	53	54	55	56	57	58	59	60
61	62	63	64	65	66	67	68	69	70
71	72	73	74	75	76	77	78	79	80
81	82	83	84	85	86	87	88	89	90
91	92	93	94	95	96	97	98	99	100

Name:_____

Skill: Addition Facts to 20
Directions: Add.

1. 7 + 6	2. 5 + 8	3. 9 + 6	4. 5 + 7	5. 9 + 9
6. 10 + 3	7. 4 + 4	8. 7 + 9	9. 5 + 5	10. 9 + 6
11. 6 + 8	12. 7 + 3	13. 2 + 5	14. 3 + 2	15. 8 + 9
16. 7 + 7	17. 5 + 9	18. 3 + 3	19. 9 + 7	20. 9 + 4
21. 10 + 4	22. 8 + 9	23. 3 + 5	24. 7 + 8	25. 6 + 9
26. 4 + 9	27. 6 + 6	28. 4 + 3		
29. 8 + 8	30. 10 + 8	31. 10 + 10	32. 3 + 4	

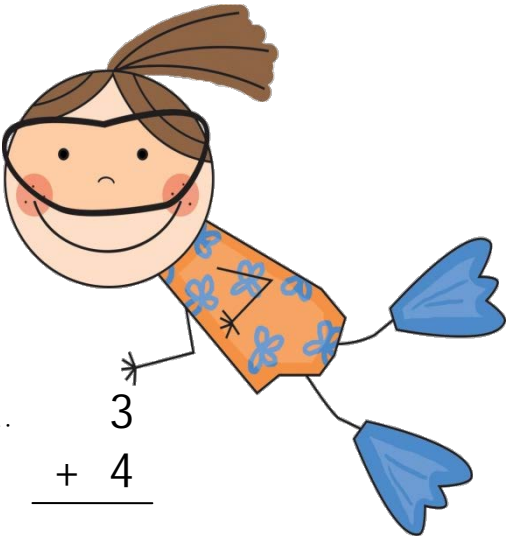

Name:_____

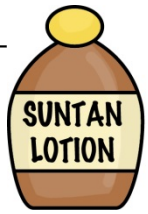

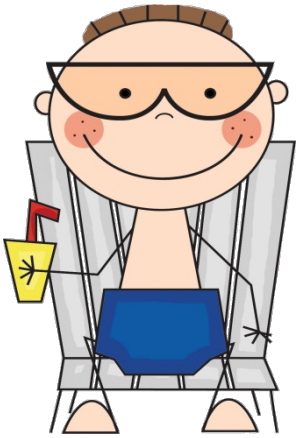

Skill: Subtraction Facts
Directions: Subtract.

1. 20 - 10	2. 18 - 6	3. 13 - 6	4. 14 - 6	5. 15 - 9
6. 13 - 3	7. 15 - 7	8. 8 - 4	9. 8 - 5	10. 14 - 7
11. 16 - 8	12. 15 - 5		13. 13 - 4	14. 7 - 4
15. 9 - 8	16. 15 - 8		17. 18 - 9	18. 18 - 8
19. 13 - 7	20. 15 - 6	21. 5 - 3	22. 9 - 5	23. 17 - 9
24. 12 - 4	25. 14 - 5	26. 13 - 4	27. 15 - 5	28. 12 - 9
29. 12 - 4	30. 13 - 10	31. 14 - 10	32. 7 - 3	33. 15 - 9

Name:_____

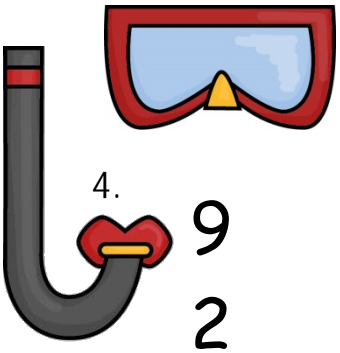

Skill: 3 Addends

Directions: Add three numbers.

1. 6 + 6 + 4 =

2. 4 + 5 + 5 =

3. 2 + 3 + 4 =

4. 9 + 2 + 3 =

5. 7 + 7 + 5 =

6. 2 + 8 + 3 =

7. 1 + 7 + 8 =

8. 3 + 9 + 1 =

9. 8 + 4 + 8 =

10. 5 + 5 + 5 =

11. 6 + 6 + 4 =

12. 4 + 5 + 5 =

13. 2 + 3 + 4 =

14. 9 + 2 + 3 =

15. 7 + 7 + 5 =

16. 2 + 8 + 3 =

17. 1 + 7 + 8 =

18. 3 + 9 + 1 =

19. 8 + 4 + 8 =

20. 5 + 5 + 5 =

Name:_____

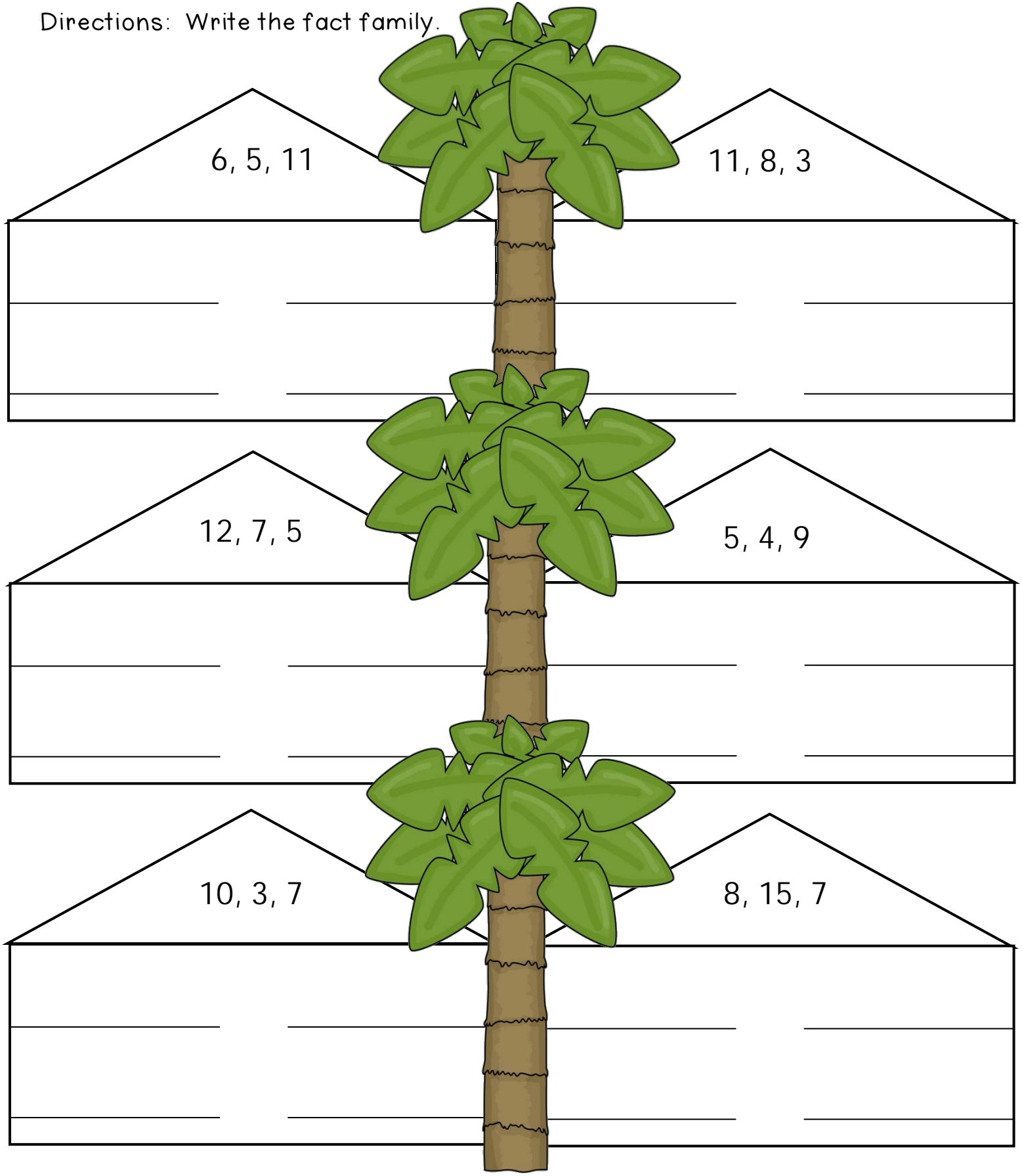

Skill: Fact Families

Directions: Write the fact family.

Name:_____

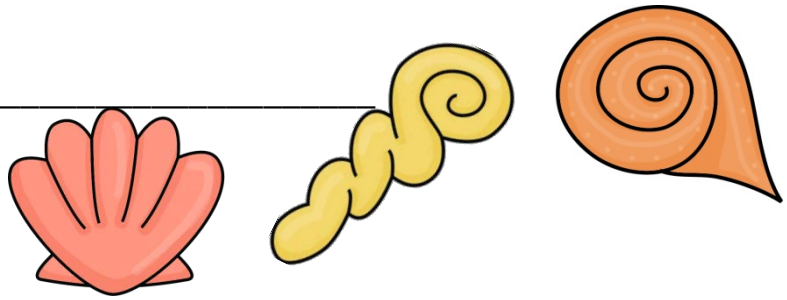

Skill: Comparing numbers

Directions: Compare. Use <, > or =.

9____10	8_____8	66_____99	25____22
89____90	59_____58	36_____36	19____39
19____18	67_____76	72_____64	22____32
98____98	31_____30	75_____75	45____43

7 + 8 _____ 7 + 9	18 _____ 9+9
6 + 7 _____ 6 + 6	4 + 3 _____ 2 + 9
4 + 7 _____ 9 + 3	5 + 4 _____ 4 + 5

Name:_____

Skill: Number & Ordinal Number Words

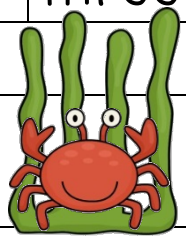

Directions: Use the word bank to write the number words and ordinal numbers.

third	fourth	sixth	first	seventh
fifth	eighth	ninth	second	tenth
six	seven	eight	ten	one
two	four	three	nine	five

2		3	
7		9	
1st		3rd	
6th		7th	
4		5	
2nd		4th	
8		5th	
10		6	
10th		9th	
8th		1	

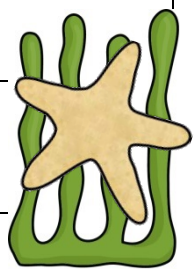

Name:_____

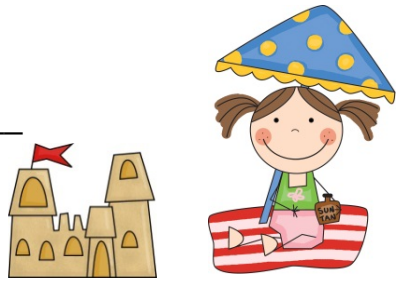

Skill: Geometry

Directions: Fill in the chart.

SHAPE	HOW MANY SIDES?	HOW MANY CORNERS?
triangle		
circle		
square		
rectangle		

Directions: Label the solid shapes.

rectangular prism	sphere	pyramid
cube	cylinder	cone

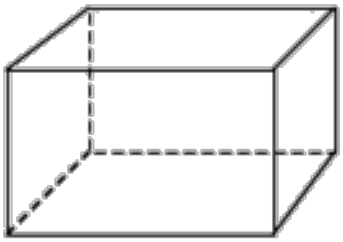

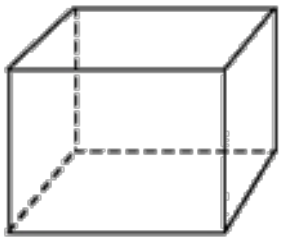

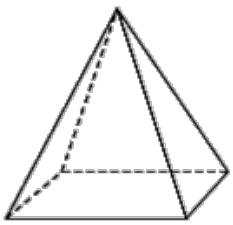

_____ _____ _____

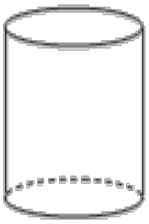

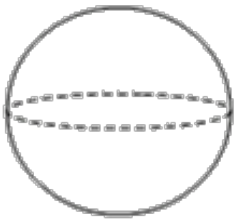

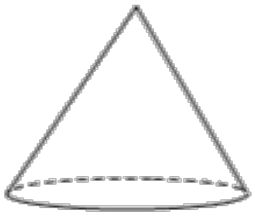

_____ _____ _____

Name:_____

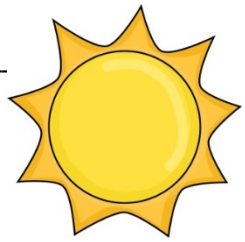

Skill: Telling Time to the hour and half hour

Directions: Write the time in the clocks.

1. 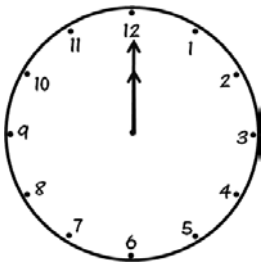

2. 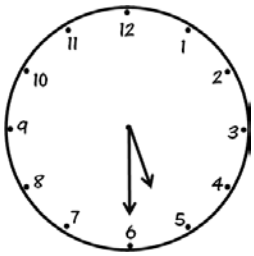

3. 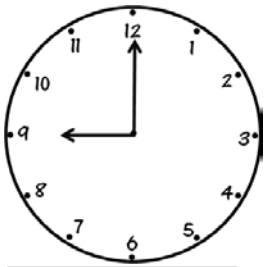

4. 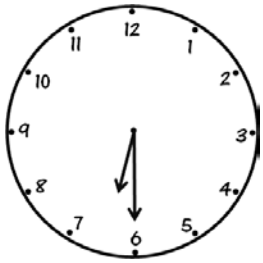

5. 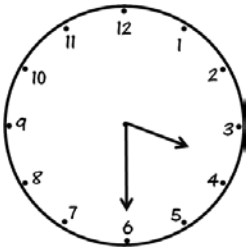

6. 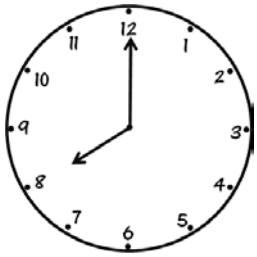

7. 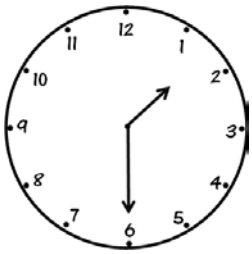

8. 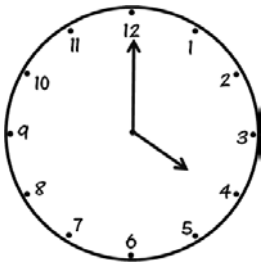

9. 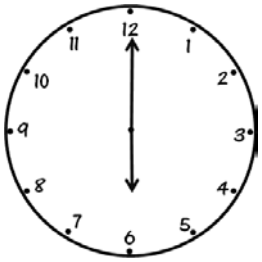

10. 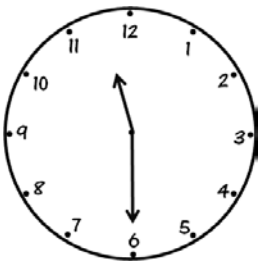

11. 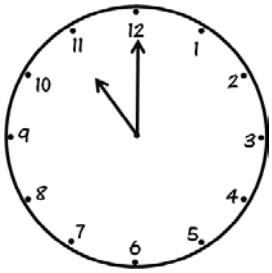

12.

13. 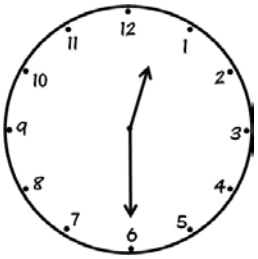

14. 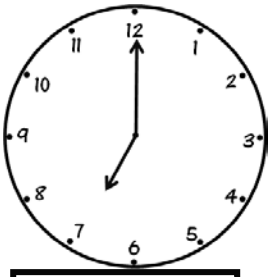

15. 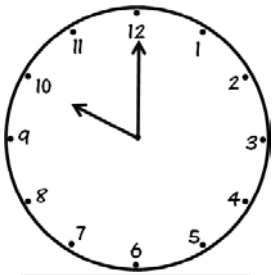

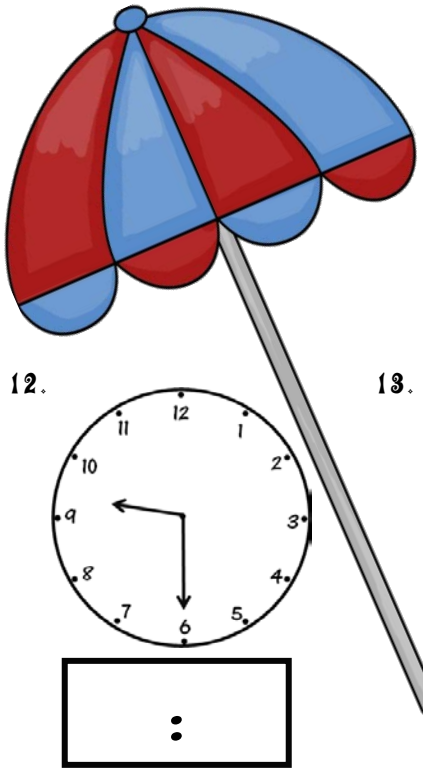

Name:_____

Skill: Fractions

Directions: Write the fraction for the shaded parts.

1.

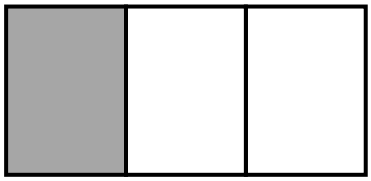

_____

2.

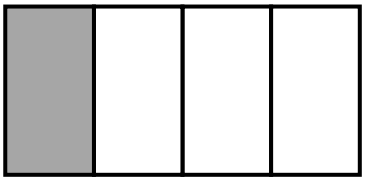

_____

3.

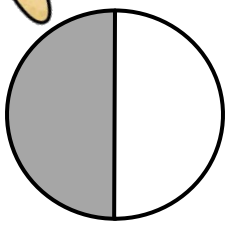

_____

4.

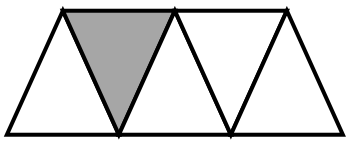

_____

5.

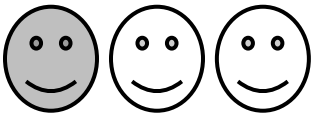

_____

6.

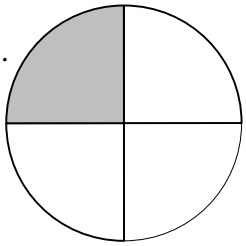

_____

7. Draw 2 equal parts.

8. Draw 3 equal parts.

9. Draw 2 equal parts.

10. Draw 4 equal parts.

Name:_____

Skill: Skip Counting / Even and Odd Numbers

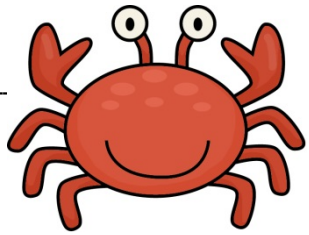

Directions: Write the missing numbers.

Circle the skip counting pattern.

1.	40	50					100	2s	5s	10s
2.	2		6		10			2s	5s	10s
3.			70		80	85		2s	5s	10s
4.	56	58		62				2s	5s	10s
5.	15	20				40		2s	5s	10s
6.			84			90	92	2s	5s	10s
7.	18		22		26			2s	5s	10s
8.	90	80			50			2s	5s	10s
9.			54	56			62	2s	5s	10s
10.	30	35						2s	5s	10s

Circle if the number is even or odd.

45	even	odd	70	even odd
34	even	odd	27	even odd
68	even	odd	12	even odd
16	even	odd	51	even odd
83	even	odd	99	even odd
5	even	odd	74	even odd
14	even	odd	20	even odd
88	even	odd	94	even odd
11	even	odd	97	even odd

Name:_____

Skill: Tally Charts
Directions: Use the tally chart to answer the questions.

Birthdays		TOTAL
Winter	𝍸	
Spring	𝍸 |	
Summer	|||	
Fall	𝍸 𝍸 |	

1. How many birthdays are during the Winter? _____

2. Which season has the least amount of birthdays?

How many?

3. Which season has the most amount of birthdays?

How many?

4. How many votes in all? _____

5. How many birthdays in Winter and Spring? _____

Write the Math fact: ☐ ○ ☐ = ☐

6. How many more birthdays in Winter than Summer? _____

Write the Math fact: ☐ ○ ☐ = ☐

7. Make tallies for the number 17. _____

Name:_____

Skill: Graphs

Directions: Use the graph to answer the questions on the following page.

Things to Do at the Beach

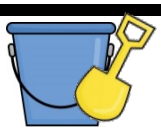

10				
9				
8				
7				
6				
5				
4				
3				
2				
1				
	Build a Sand Castle 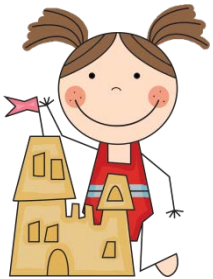	Swim in the Ocean 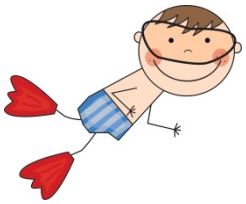	Look for Seashells 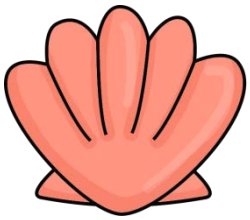	Play Ball 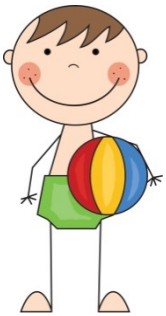

Name:_____

Skill: Graphs

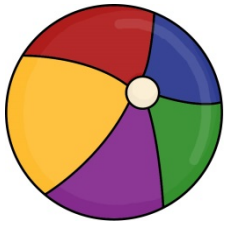

Directions: Use the graph to answer the questions.

1. What is the title of the graph?

_____

2.

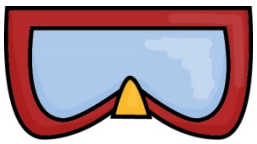

How many children chose each activity?

Build a sand castle _____ Swim in the ocean _____

Look for seashells _____ Play ball _____

3. Which activity was chosen the most? _____

4. Which activity was chosen the least? _____

5.

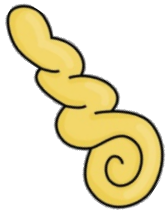

How many <u>more</u> children chose building sand castles than looking for shells? _____ more

6. How many <u>fewer</u> children chose play ball than swim in the ocean? _____ fewer

7. How many children voted in all? _____

8. How many children chose build a sand castle and look for shells? _____ in all

9. What would you vote for? _____

10.

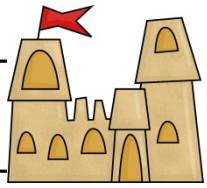

Why? _____

_____

Name:_____

Skill: Word Problems

Directions: Read and solve the word problems. Write the number sentence.

1.

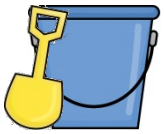

There were 7 buckets and 8 shovels.
   How many in all?

   _____ in all

2.

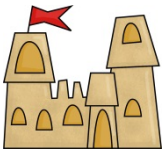

There were 12 children building a sand castle. 7 of them went to swim in the ocean. How many children were left building the sand castle?

   _____ children

3.

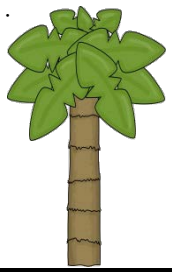

Bill and Sam went for a bike ride. They each saw 9 palm trees. How many palm trees did they see in all?

   _____ palm trees in all

4.

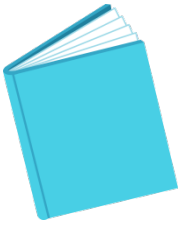

Jan read 5 books in June. She read 8 books in July. How many books did Jan read in all?

   _____ books in all

5.

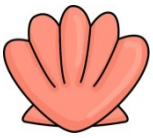

Josh found 13 seashells. He gave 6 to his sister. How many shells did he have left?

   _____ seashells in all

Name:_____

Skill: Word Problems

Directions: Read and solve the word problems. Write the number sentence.

1.

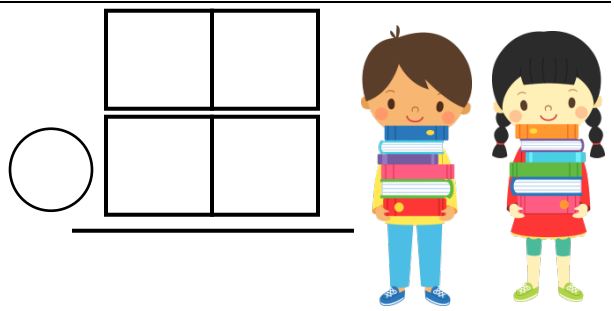

There were 65 students in 1st grade.
   23 were girls.
   How many were boys?

   _____ boys

2.

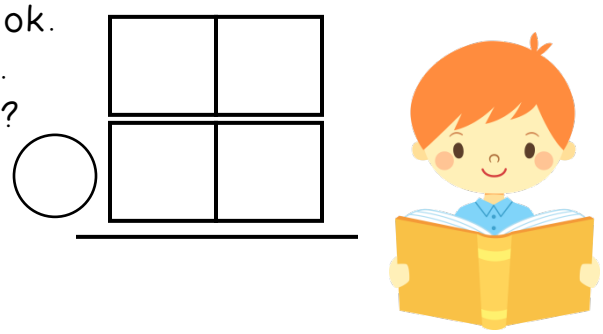

On Monday, Stan reads 54 pages in his book.
   On Tuesday, he read 42 pages in his book.
   How many pages did Stan read altogether?

   _____ pages altogether

3.

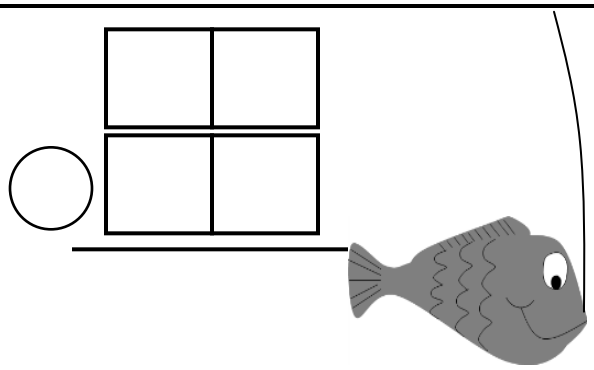

Barb caught 34 fish on vacation.
   Mike caught 1 more fish than Barb.
   How many fish did they catch in all?

   _____ fish in all

4.

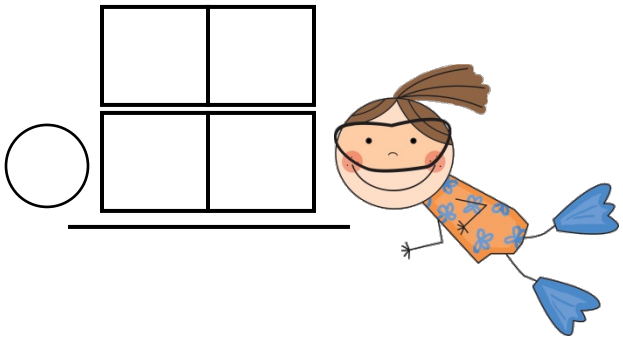

29 swimmers were in the ocean.
   14 came in to eat lunch.
   How many swimmers stayed in the ocean?

   _____ swimmers

5.

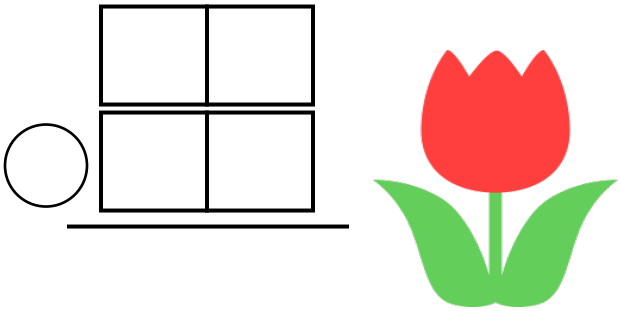

There were 67 flowers in Pat's garden.
   She picked 14 flowers.
   How many flowers were left?

   _____ flowers

Name:_____

Skill: Place Value~ Tens and Ones
Directions: Write the number.

1. 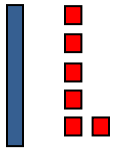 _____	2. 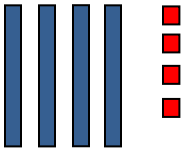 _____	3. 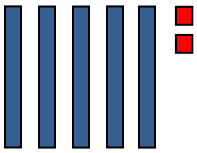 _____
4. 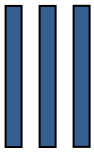 _____	5. 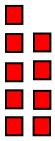 _____	6. 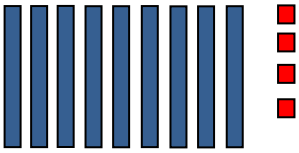 _____

Write the number.

7. 7 tens and 5 ones _____

8. 3 tens and 2 ones _____

9.

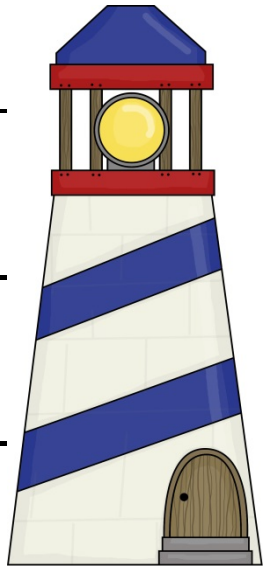

6 tens and 8 ones _____

Write how many tens and ones.

10. 81= _____ tens and _____ ones

11. 62= _____ tens and _____ ones

12. 90= _____ tens and _____ ones

Name:_____

Skill: Addition & Subtraction

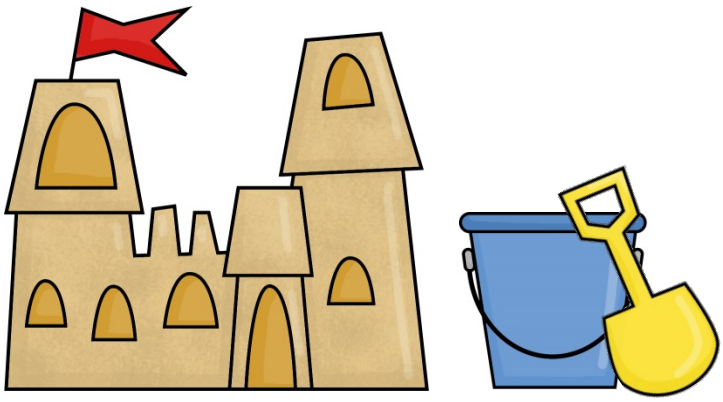

Directions: Write the missing number to make the equation true.

1. _____+3 = 7	2. _____+ 9=12	3. _____+ 8=15	4. _____+ 9=18
5. 5+_____= 12	6. 6+_____=13	7. 4+_____=11	8. 7+_____ =17
9. _____- 3 = 9	10. _____- 5= 3	11. _____- 7= 5	12. _____- 6=12
13. 15-_____= 8	14. 12-_____=10	15. 11-_____=11	16. 9-_____ =4
17. _____+8 =12	18. _____+ 9=17	19. _____+ 4=15	20. _____+ 9=10
21. 8+_____= 11	22. 5+_____=10	23. 4+_____=8	24. 7+_____ =14

9. _____- 4 = 10	10. _____- 2= 16
13. 18-_____= 9	14. 12-_____=12

Name:_____

Skill: 100 Chart

Directions: Fill in the missing numbers.

1									
									20
							28		
				35					
41									
					56				
	62								
			74						
						87			
91									100

Write in the numbers to tell one less, one more, ten less, or ten more.

One Less	#	One More
	55	
	23	
	78	
	99	
	34	

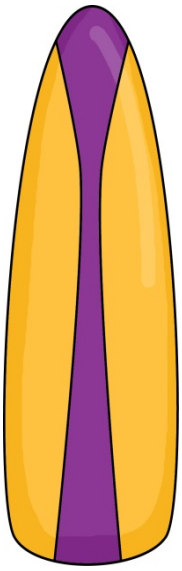

Ten Less	#	Ten More
	22	
	36	
	71	
	80	
	47	

Name:_____

Skill: Subtraction- Subtracting 2 Digit Numbers (no borrowing)

Directions: Subtract tens and ones.

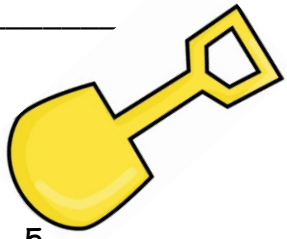

1. 35 - 13 = ____
2. 77 - 10 = ____
3. 57 - 56 = ____
4. 30 - 20 = ____
5. 75 - 52 = ____
6. 88 - 63 = ____
7. 29 - 0 = ____
8. 86 - 31 = ____
9. 53 - 42 = ____
10. 65 - 4 = ____
11. 25 - 13 = ____
12. 90 - 20 = ____
13. 48 - 31 = ____
14. 76 - 70 = ____
15. 38 - 7 = ____
16. 61 - 50 = ____
17. 58 - 35 = ____
18. 42 - 21 = ____
19. 78 - 40 = ____
20. 39 - 16 = ____
21. 52 - 52 = ____
22. 40 - 20 = ____
23. 62 - 32 = ____
24. 29 - 7 = ____
25. 30 - 10 = ____
26. 38 - 23 = ____
27. 55 - 25 = ____
28. 46 - 33 = ____

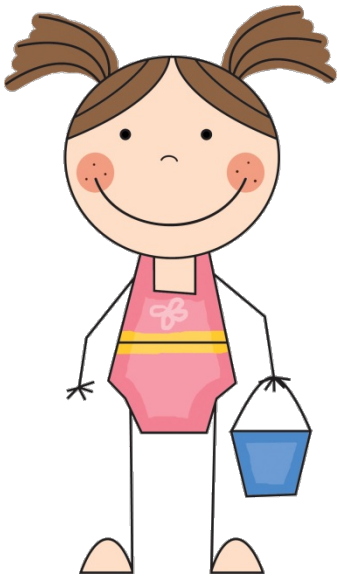

Name:_____

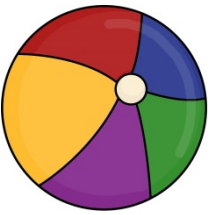

Skill: Addition- Adding 2 Digit Numbers (no regrouping)
Directions: Add tens and ones.

1. 33 + 53 = ____
2. 61 + 20 = ____
3. 42 + 36 = ____
4. 70 + 3 = ____
5. 55 + 24 = ____
6. 80 + 5 = ____
7. 37 + 20 = ____
8. 54 + 33 = ____
9. 80 + 10 = ____
10. 15 + 54 = ____
11. 73 + 3 = ____
12. 10 + 20 = ____
13. 68 + 31 = ____
14. 50 + 10 = ____
15. 61 + 7 = ____
16. 92 + 3 = ____
17. 20 + 25 = ____
18. 32 + 21 = ____
19. 82 + 10 = ____
20. 61 + 16 = ____
21. 52 + 43 = ____
22. 40 + 20 = ____
23. 55 + 10 = ____
24. 21 + 37 = ____
25. 30 + 30 = ____
26. 14 + 73 = ____
27. 35 + 20 = ____
28.

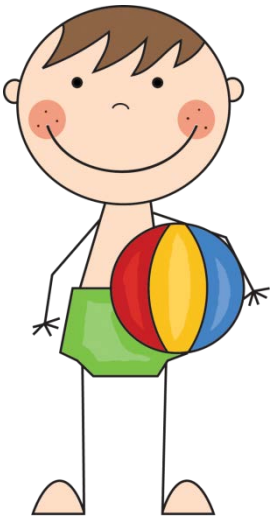

46 + 33 = ____